B. Sc 2nd Semester (Programme) Practical Examination, 2020-2021

ZOOLOGY

Course Title: Comparative Anatomy and Developmental Biology of Vertebrates.

Course Code: SPZOO/201/C-1B

Time: 2 PM – 4 PM (2 Hours) **Full Marks:** 15

Q 1. Identify the following specimens with reasons: 6 x 1½ = 9

A)

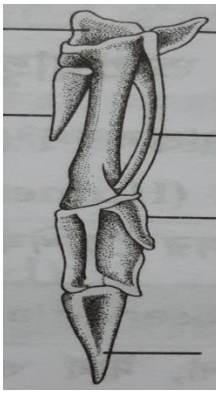

B)

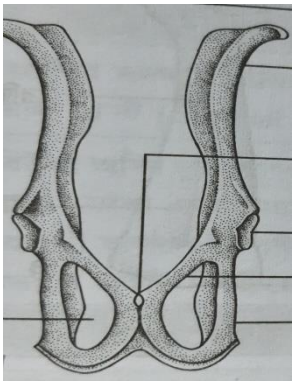

C)

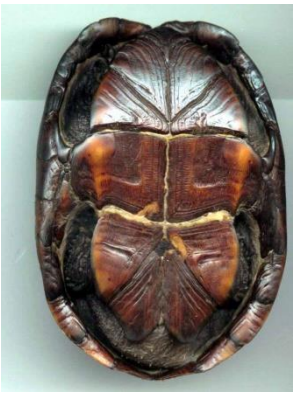

D)

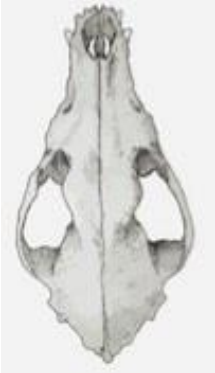

E)

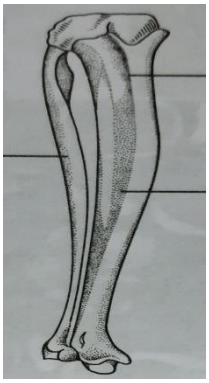

F)

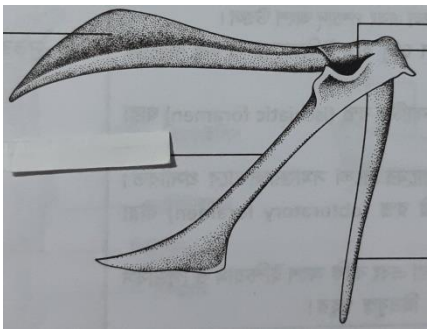

Q 2. Write the identifying characters of the following diagrams: 3 x 2 = 6

A)

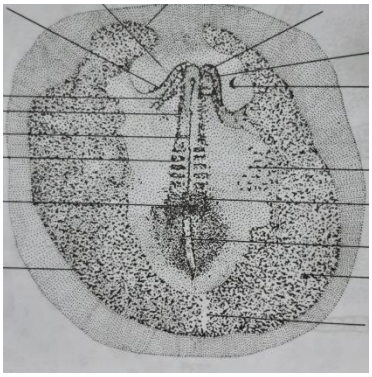

B)

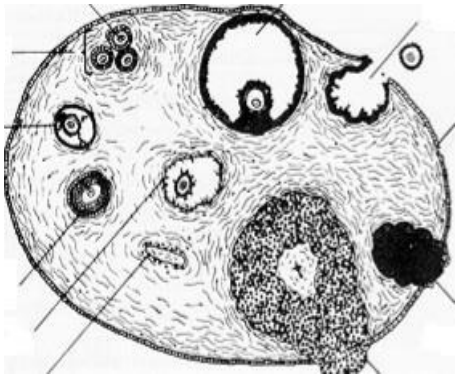

C)

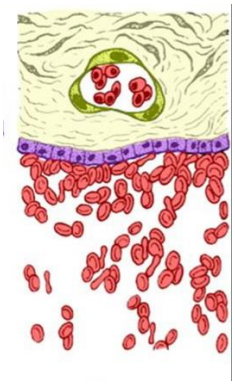

<u>NOTE:</u> Submit your answer script either through e-mail (zoo2020logy@gmail.com) or WhatsApp (7908731207).